Name: _____

Decimals: Hundredths and Tenths

Write the decimal <u>and</u> the fraction of each shaded part.

a.

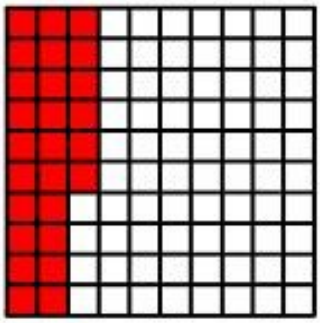

_____

b.

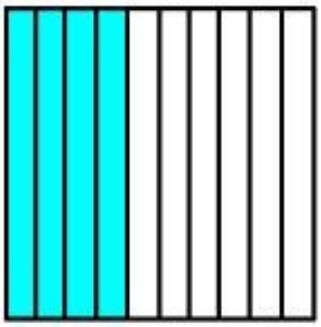

_____

c.

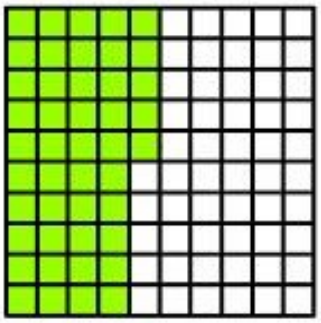

_____

d.

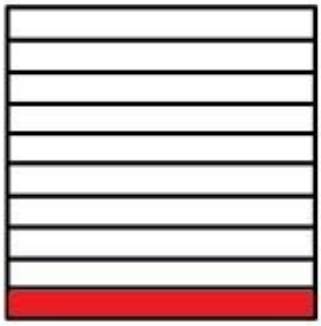

_____

e.

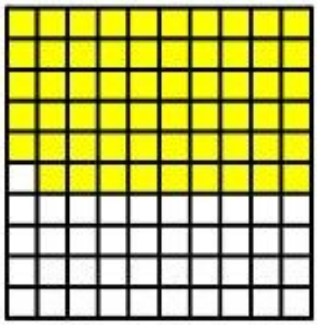

_____

f.

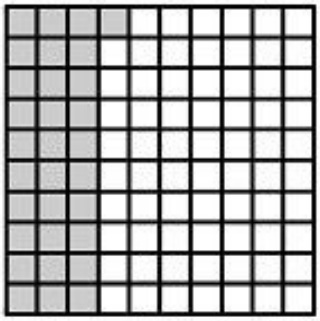

_____

g.

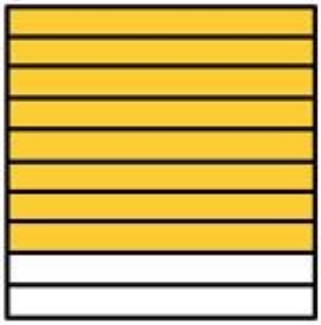

_____

h.

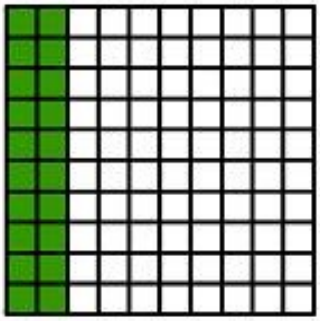

_____

i.

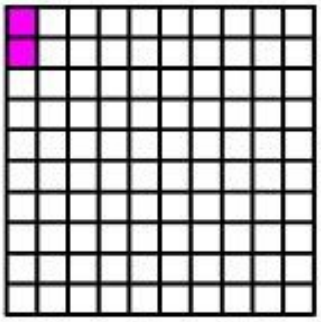

_____

j.

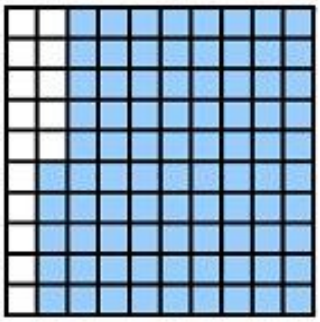

_____

k.

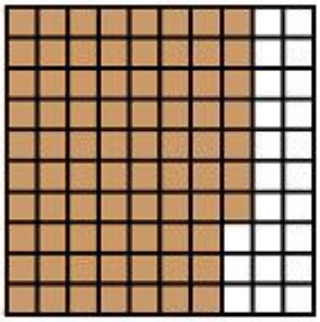

_____

l.

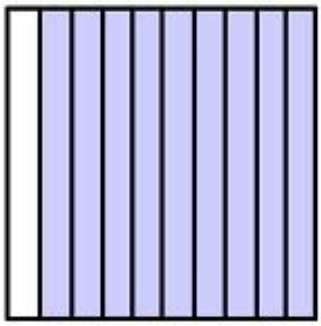

_____

Name: _____

Decimals: Hundredths and Tenths

Write the decimal and the fraction of each shaded part.

a.

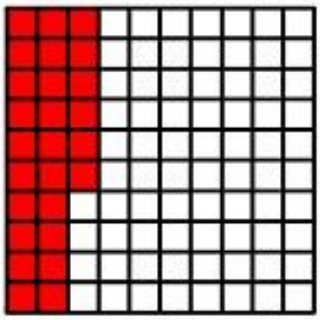

0.26 26/100

b.

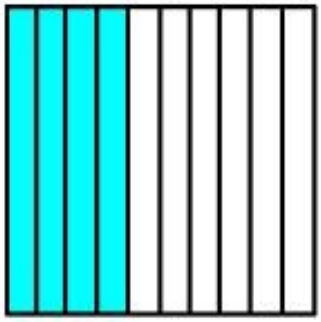

0.4 4/10

c.

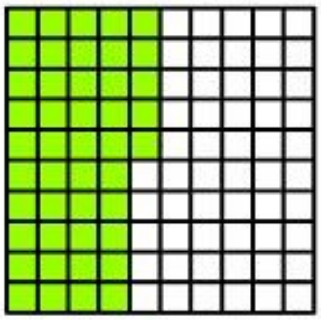

0.45 45/100

d.

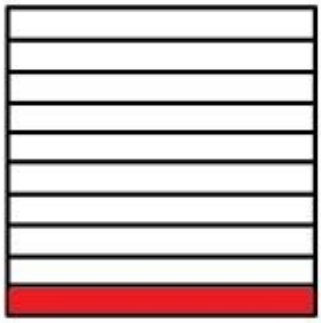

0.1 1/10

e.

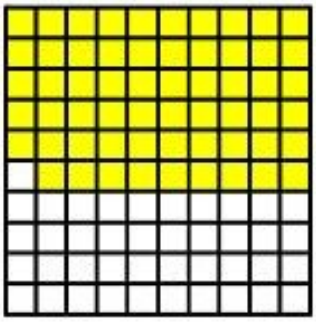

0.59 59/100

f.

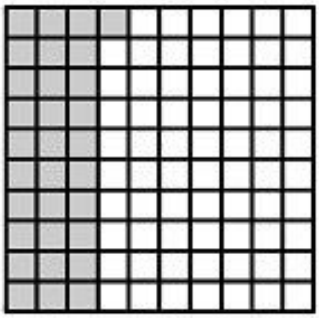

0.31 31/100

g.

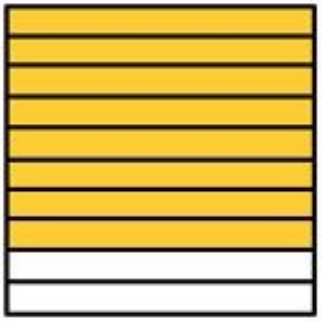

0.8 8/10

h.

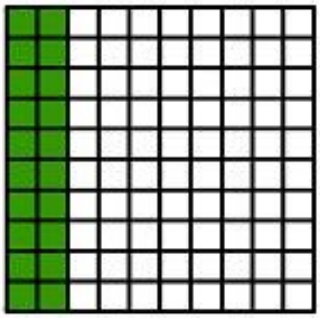

0.20 20/100

i.

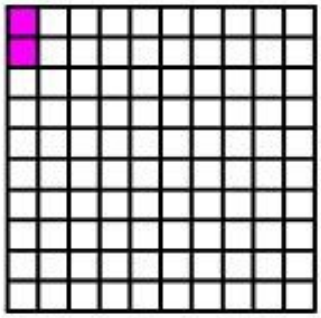

0.02 2/100

j.

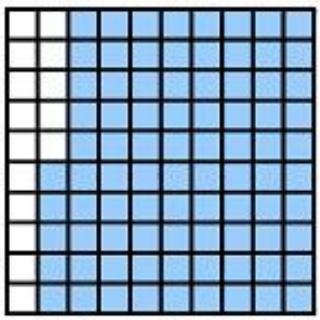

0.85 85/100

k.

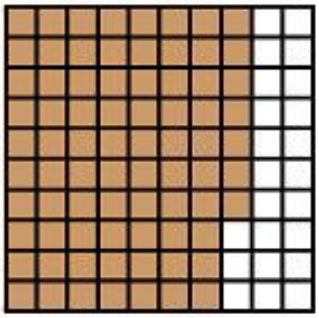

0.77 77/100

l.

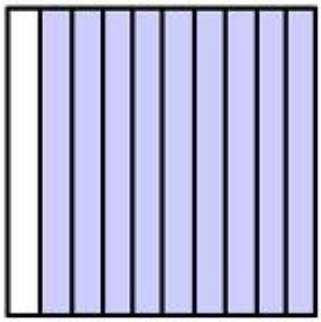

0.9 9/10