Name: _____

Volume Cubes

Count the cubes and write the volume of each shape.
The first one has been done for you as an example.

a.

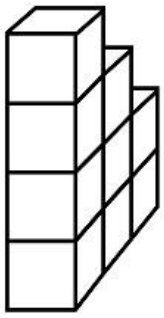

b.

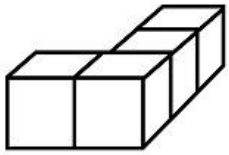

c.

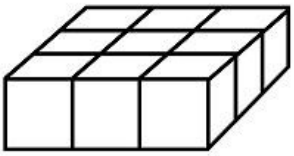

d.

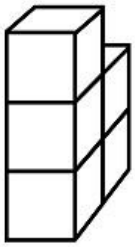

9 cubic units

e.

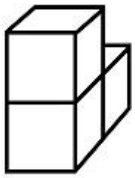

f.

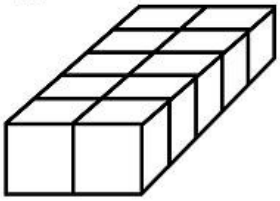

g.

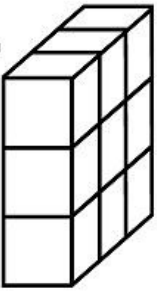

h.

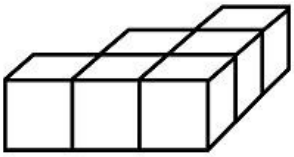

i.

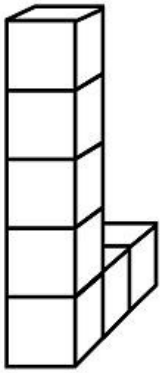

j.

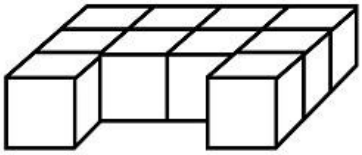

k.

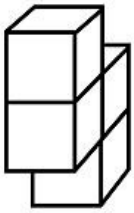

l.

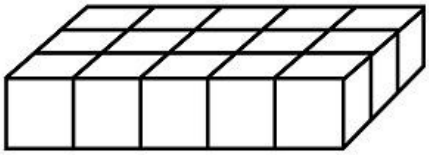

Name: _____

Volume Cubes - Answer Key

Count the cubes and write the volume of each shape.
The first one has been done for you as an example.

a.

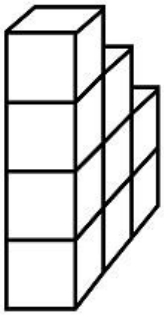

9 cubic units

b.

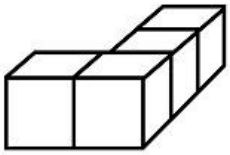

4 cubic units

c.

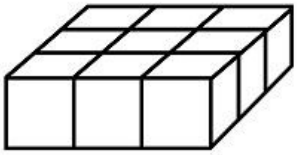

9 cubic units

d.

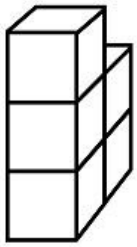

5 cubic units

e.

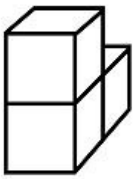

3 cubic units

f.

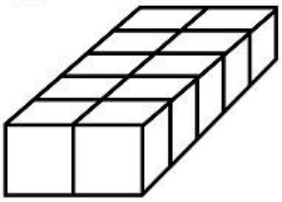

10 cubic units

g.

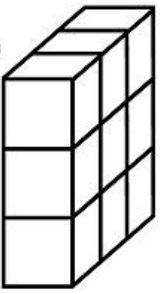

9 cubic units

h.

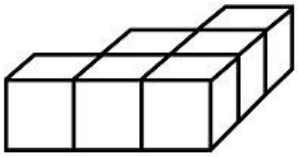

6 cubic units

i.

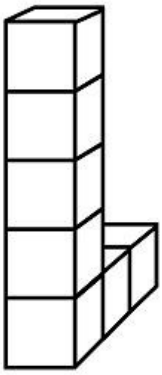

10 cubic units

j.

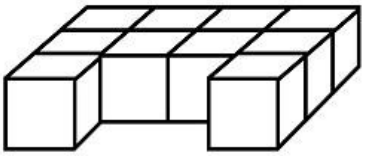

10 cubic units

k.

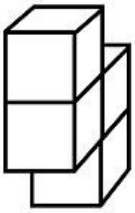

4 cubic units

l.

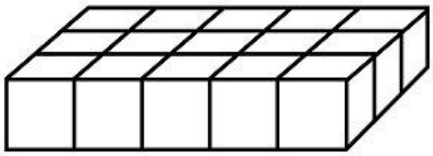

15 cubic units